My Rainbow Fish Maths Workbook

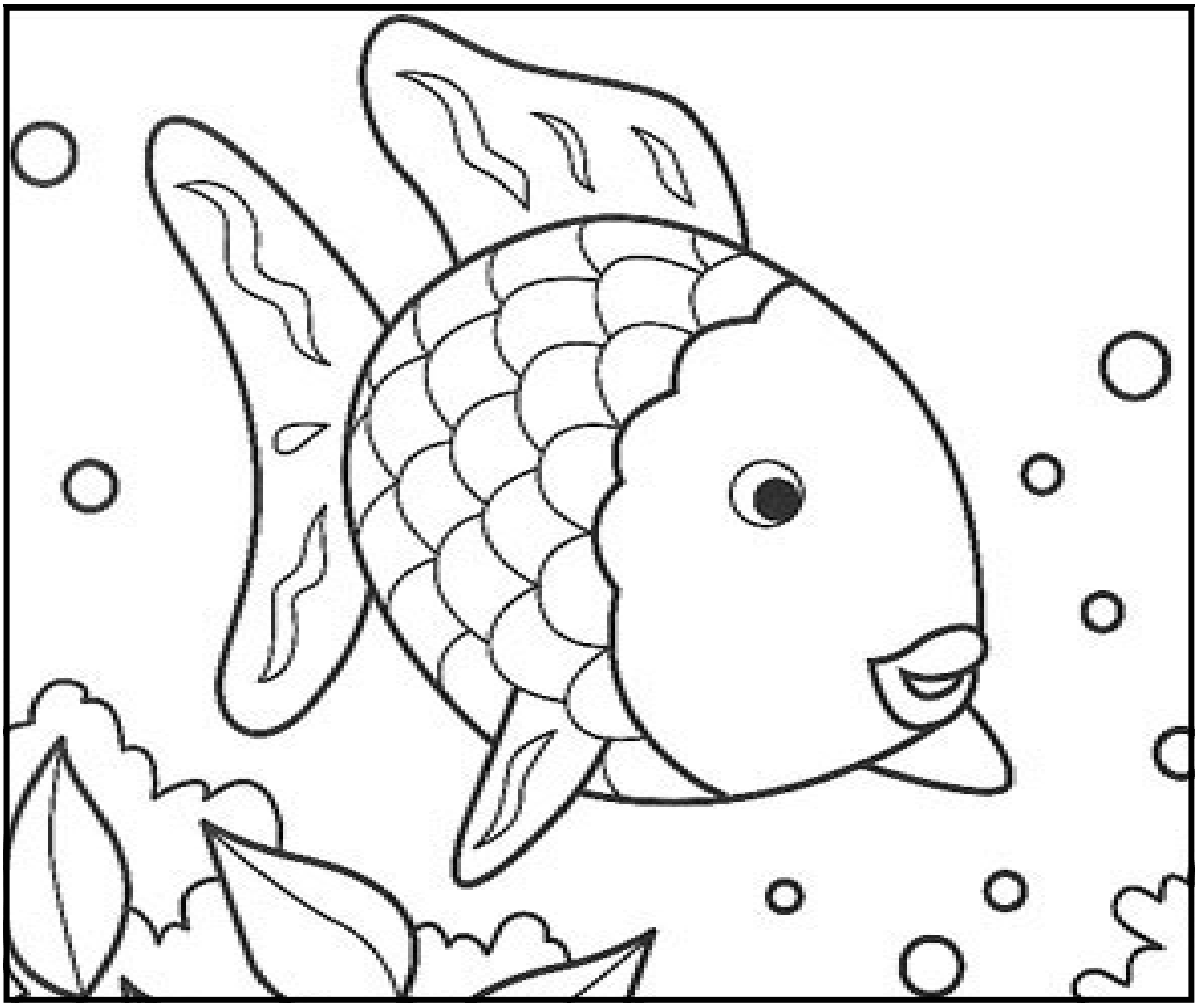

Name: _____

Class: _____

Name: _____ Date: _____

Draw the scales

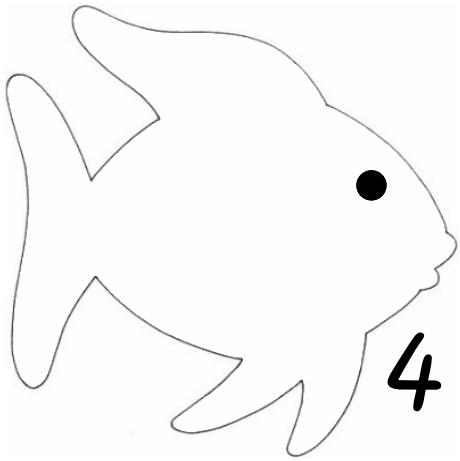

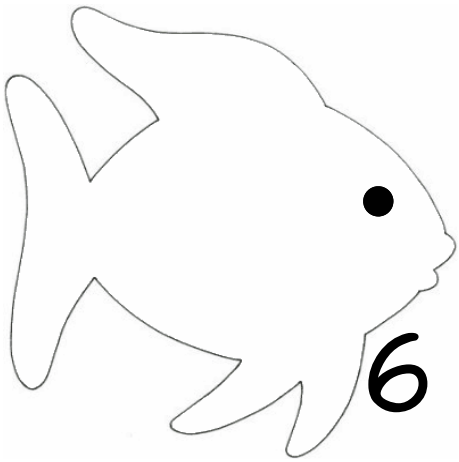

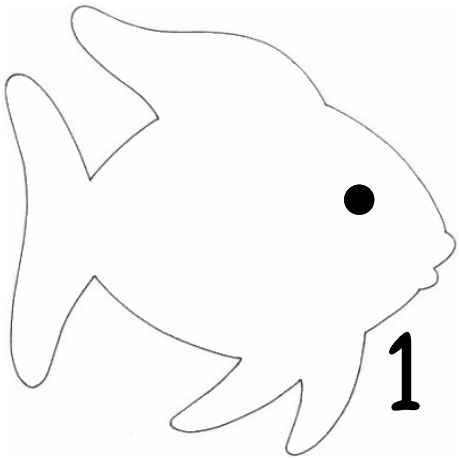

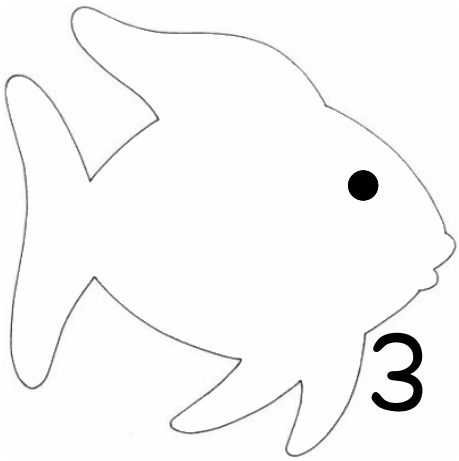

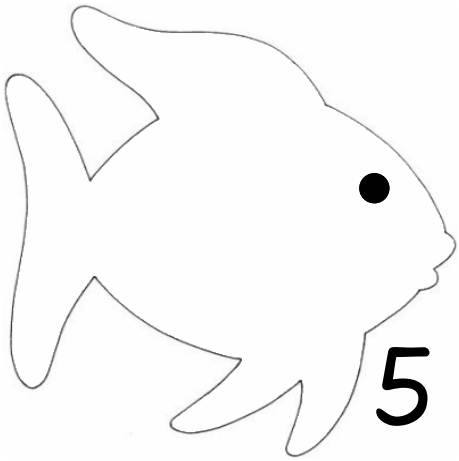

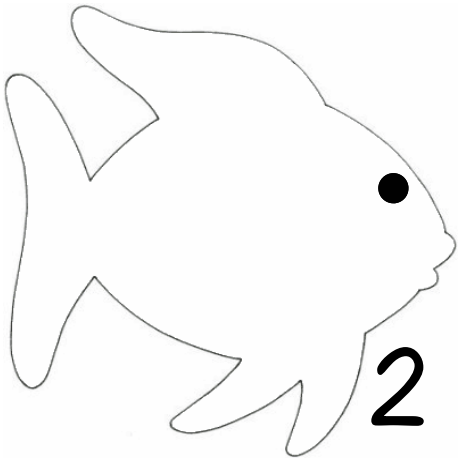

Name: _____ Date: _____

Add one more scale to each fish

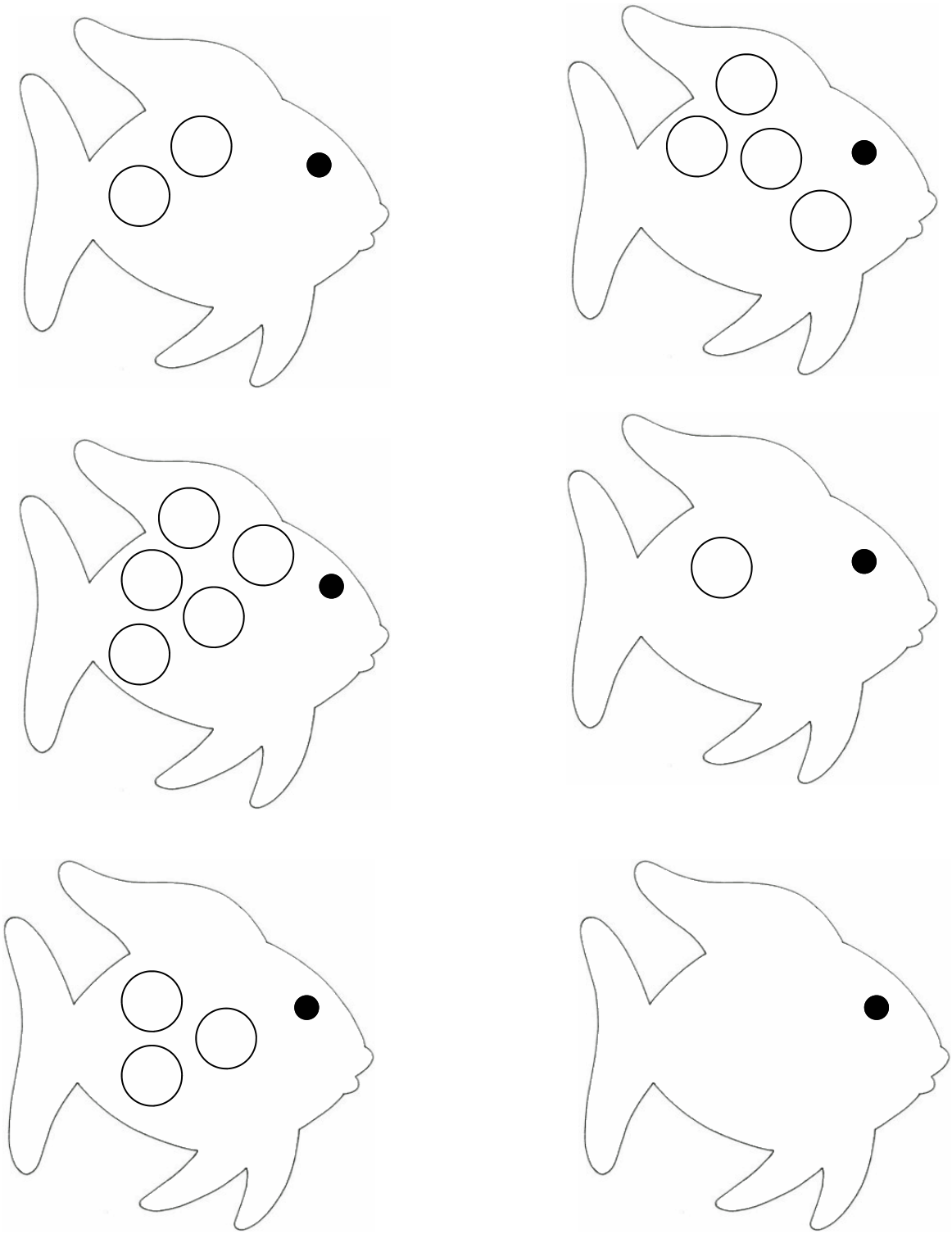

Name: _____ Date: _____

How Many Fish?

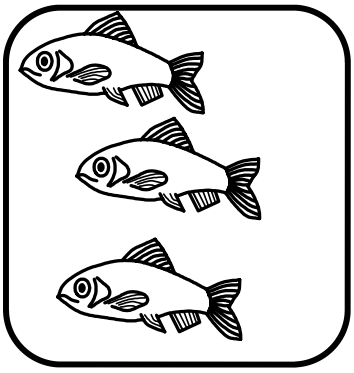

+

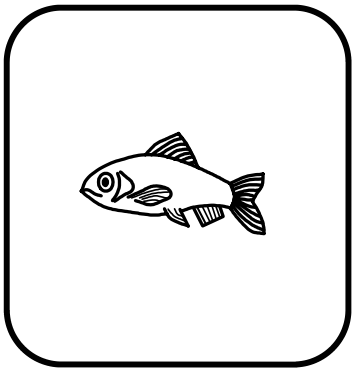

=

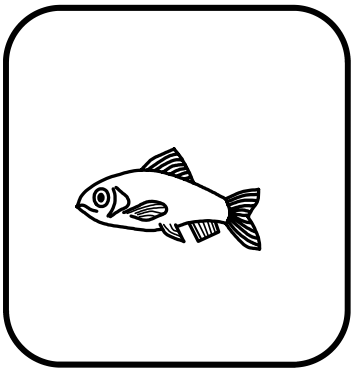

+

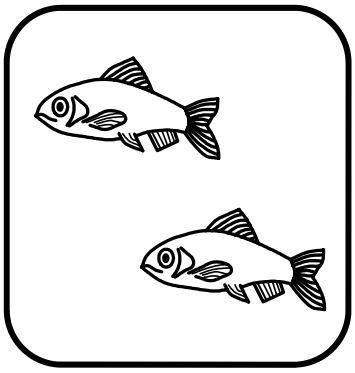

=

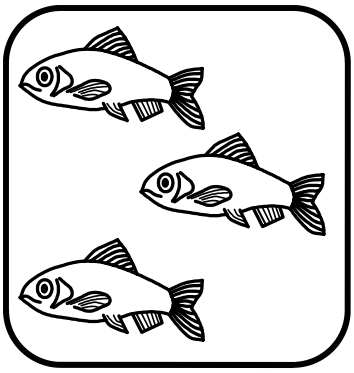

+

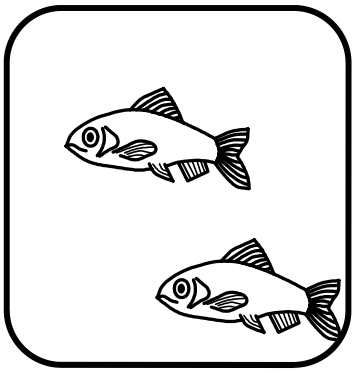

=

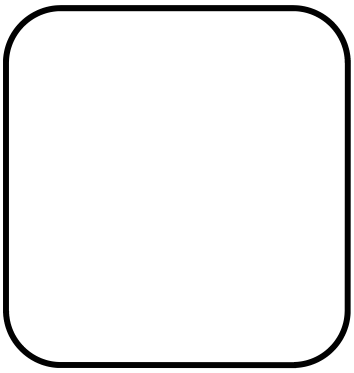

+

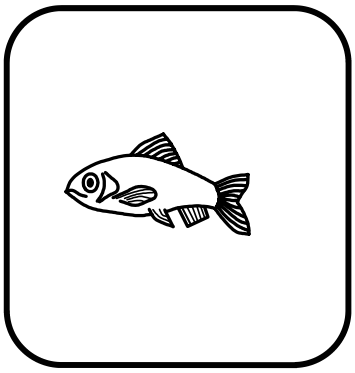

=

Name: _____ Date: _____

Draw One Less

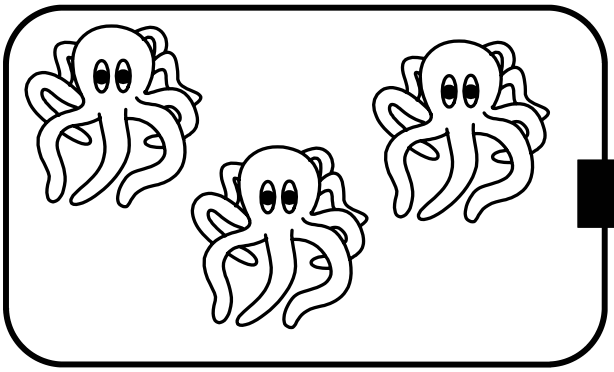

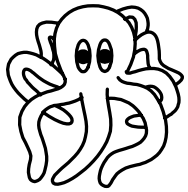

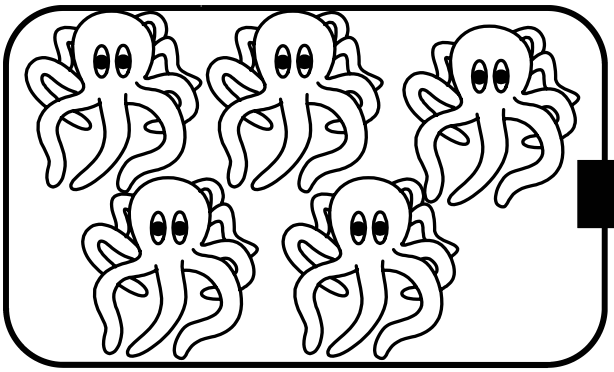

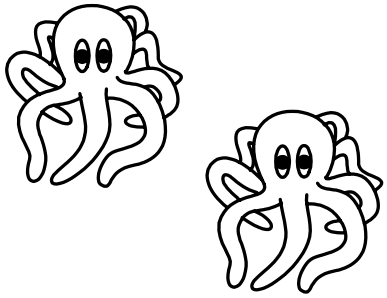

Name: _____ Date: _____

Complete the patterns

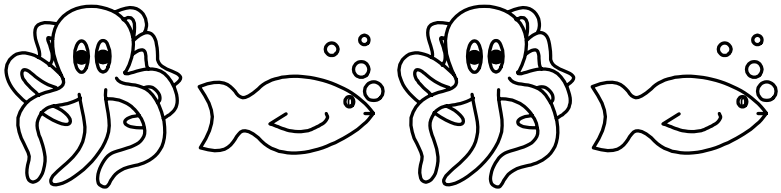

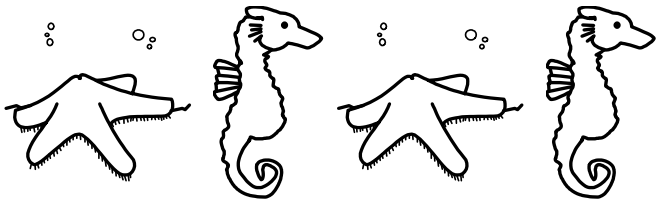

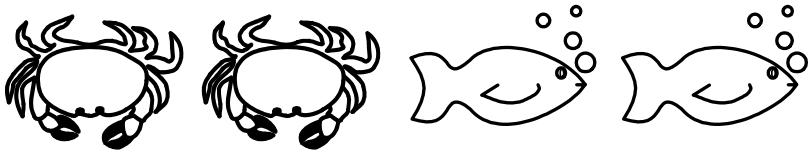

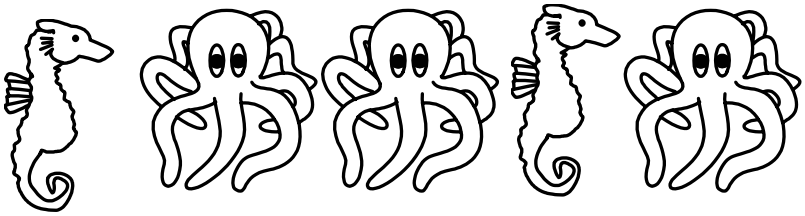

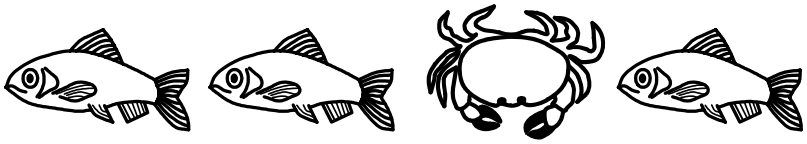

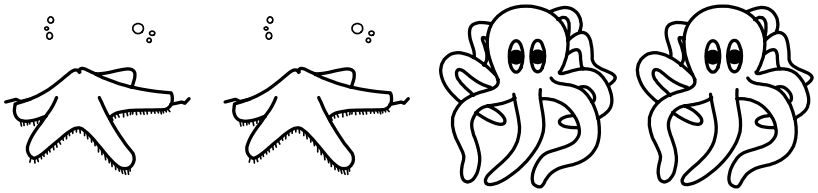